Square centimetre (1 cm^2) as a unit of measuring area

Group Activity 1

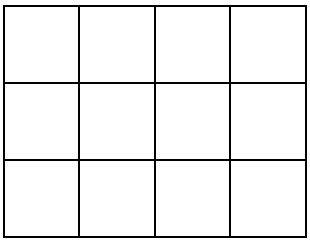

Exercise A

a)

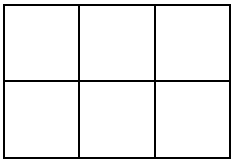

b)

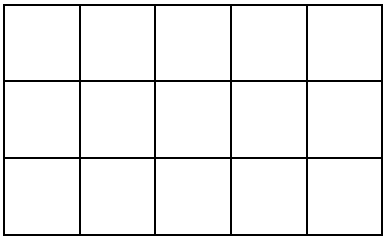

c)

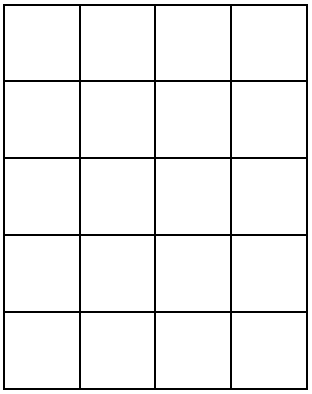

Use of one centimetre square (1 cm^2) to find area

Group Activity 2

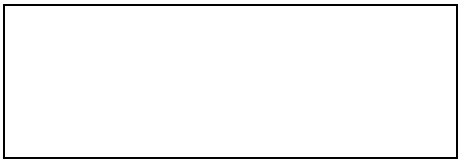

Exercise B

a)

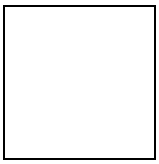

b)

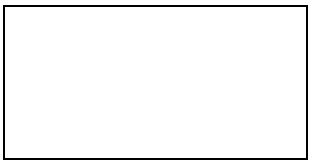