Finding area of rectangles and squares by counting one centimetre squares

Group Activity 3

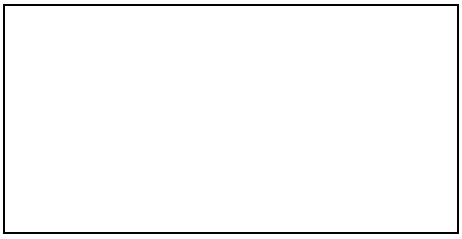

Exercise C

1. 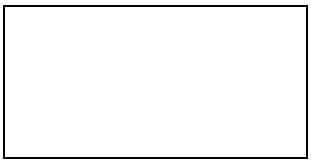

2. 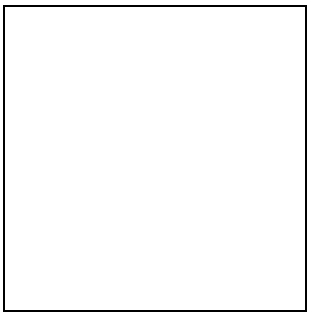

3. 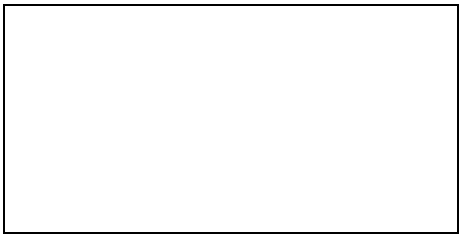

4. 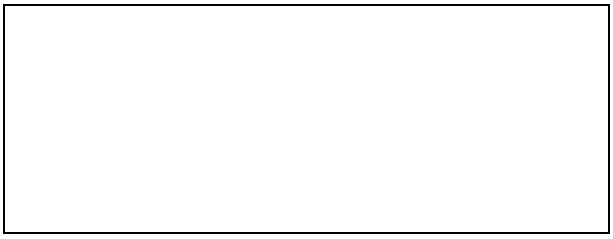

5. 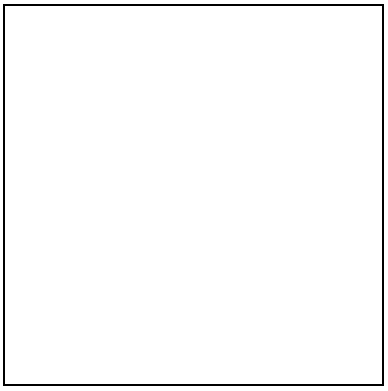

6. 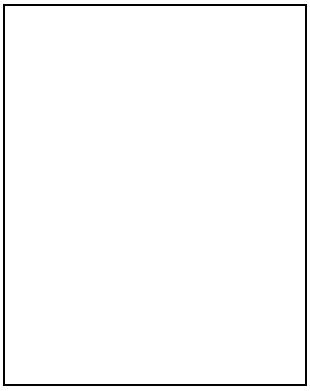